How many suns are there?

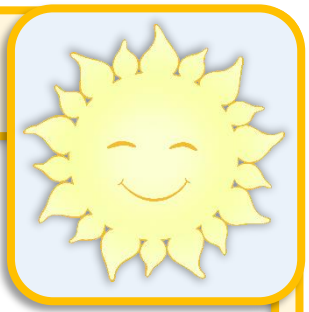

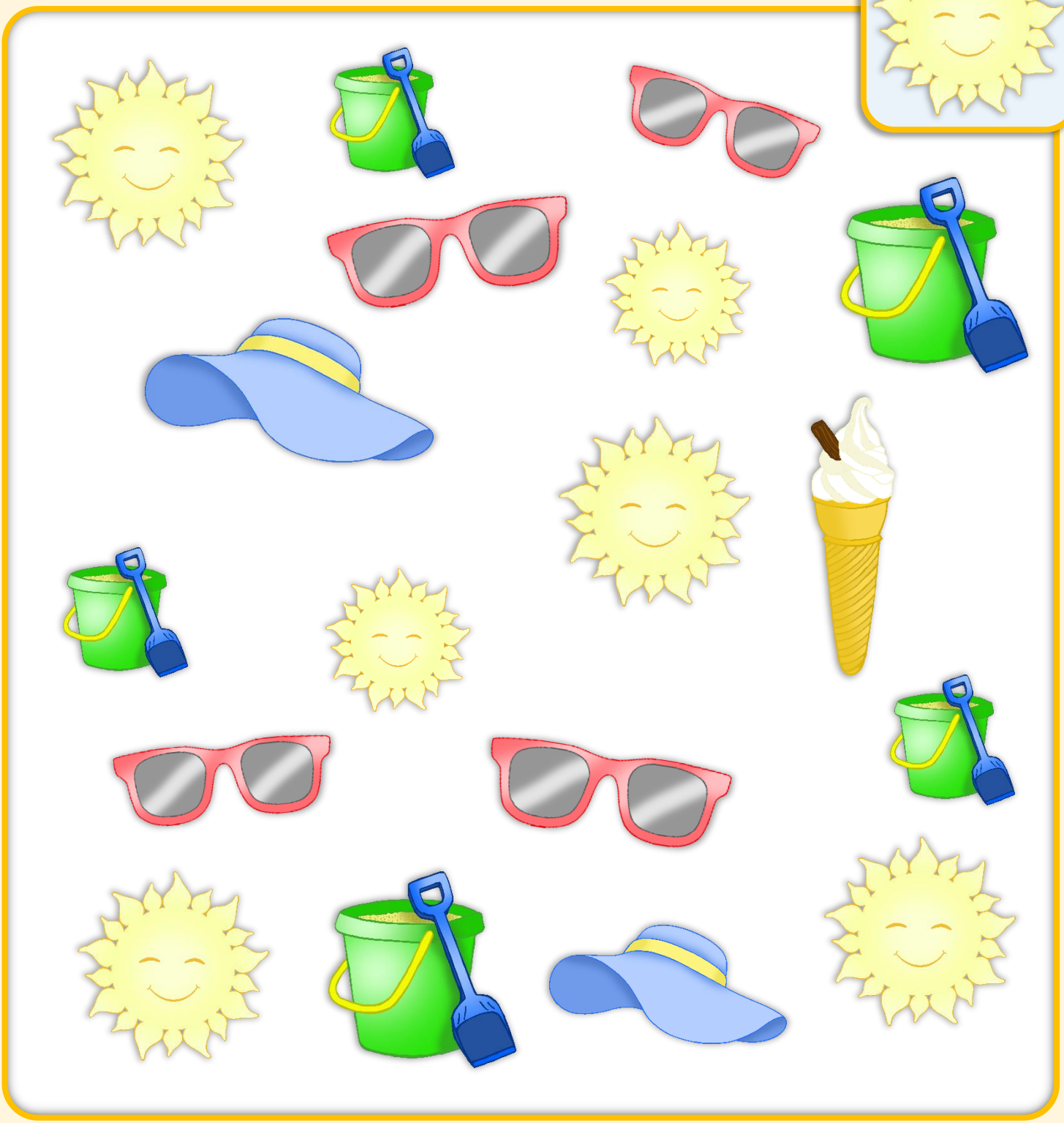

3	6	7

© 2022 Little Owls Resources

How many buckets are there?

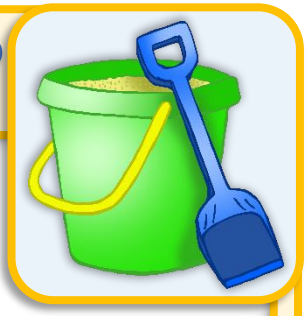

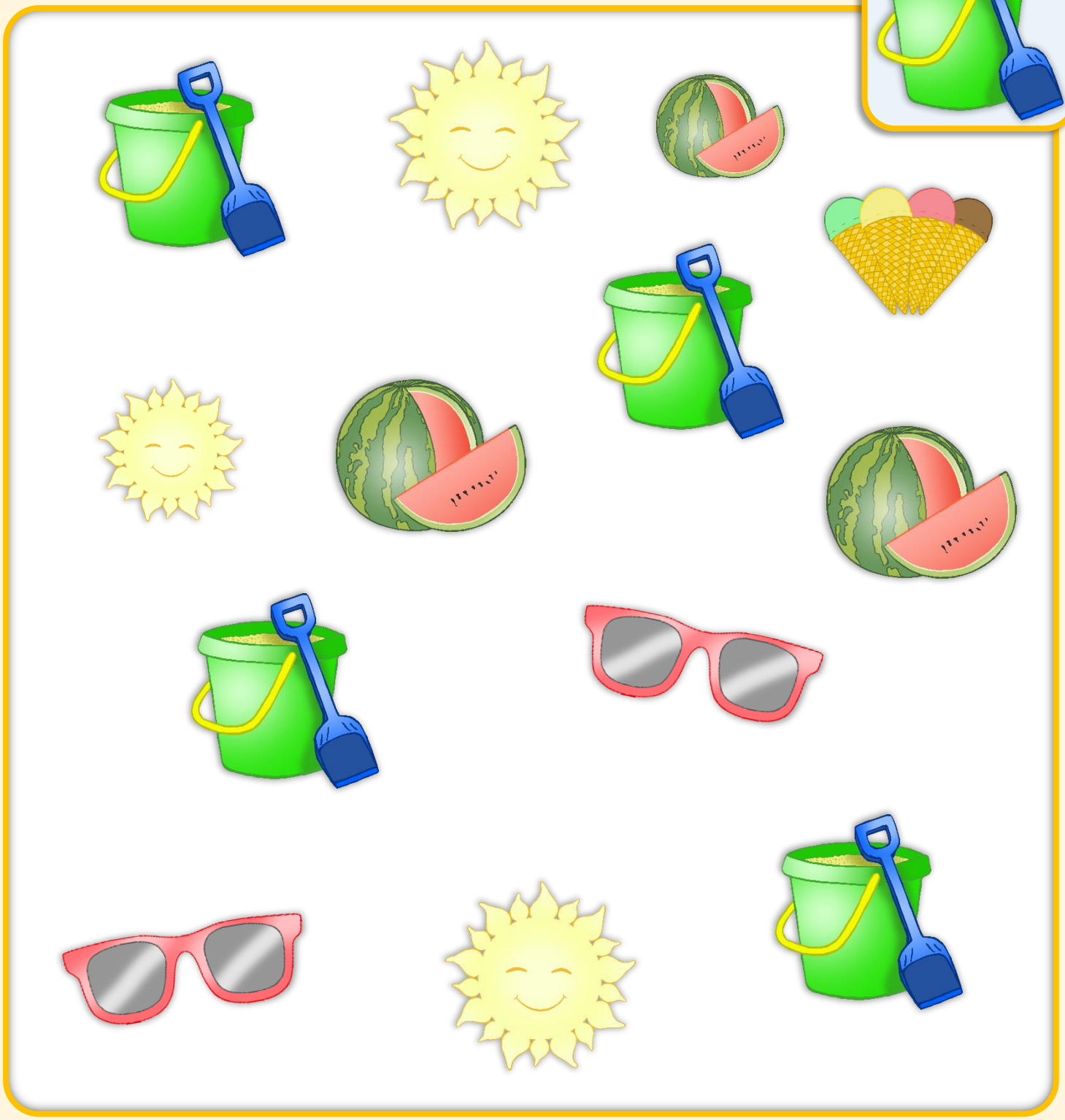

8	6	4

© 2022 Little Owls Resources

How many sunglasses are there?

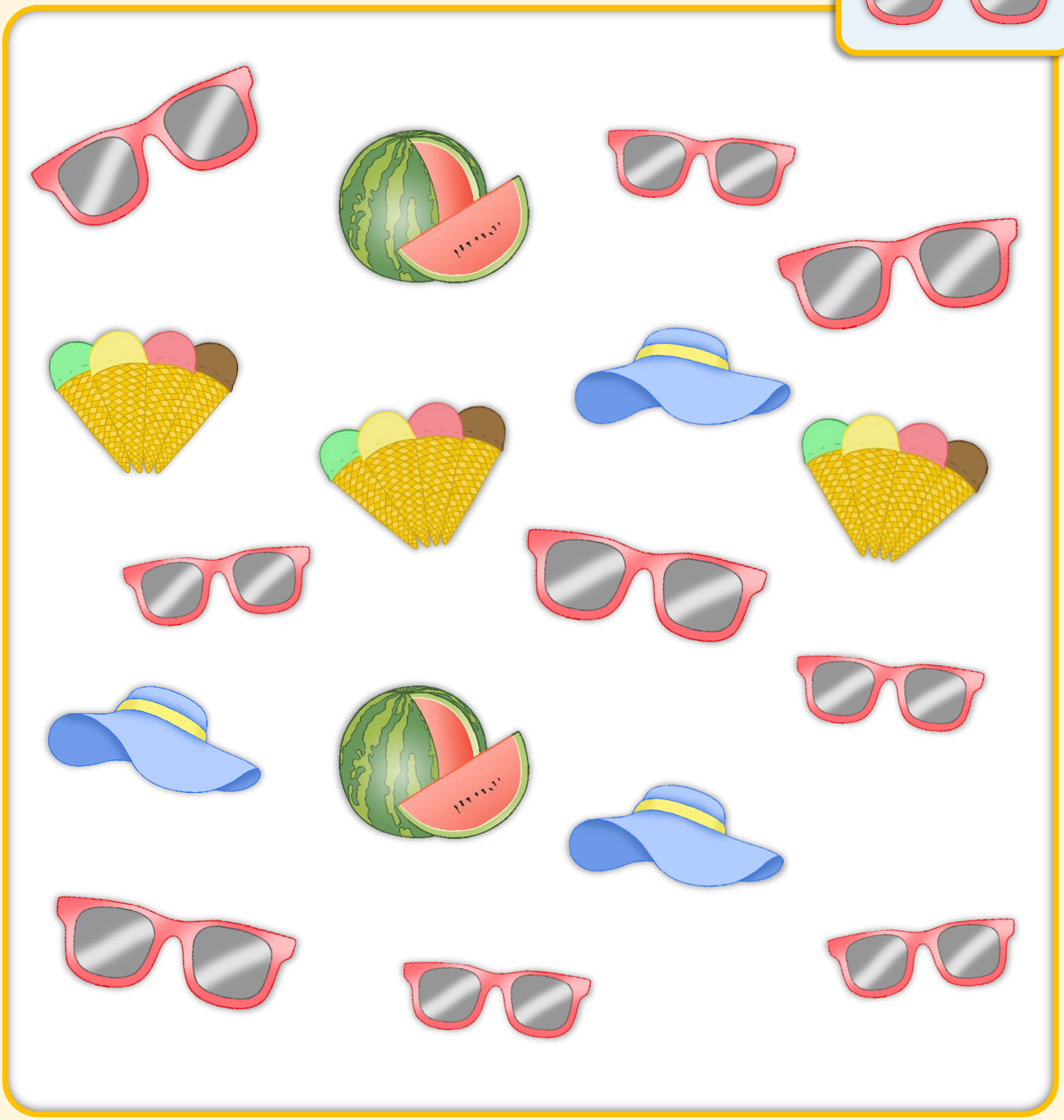

5	9	3

© 2022 Little Owls Resources

How many ice-creams are there?

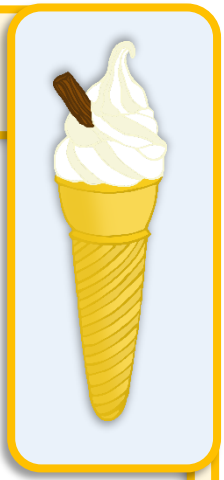

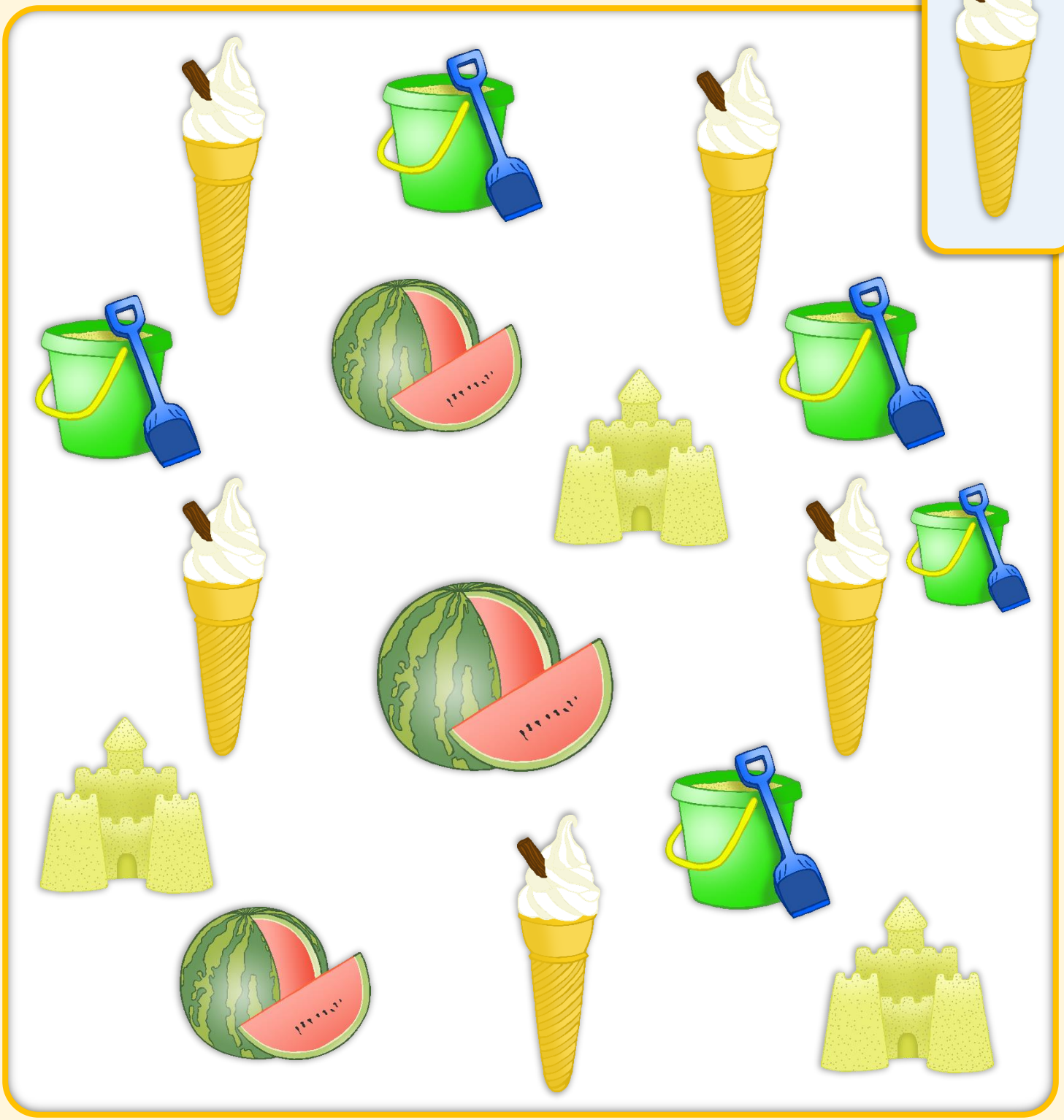

3	5	9

© 2022 Little Owls Resources

How many sandcastles are there?

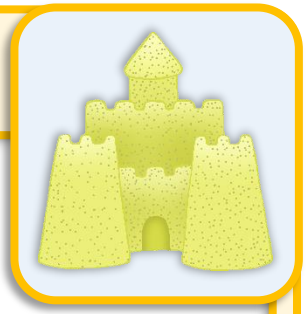

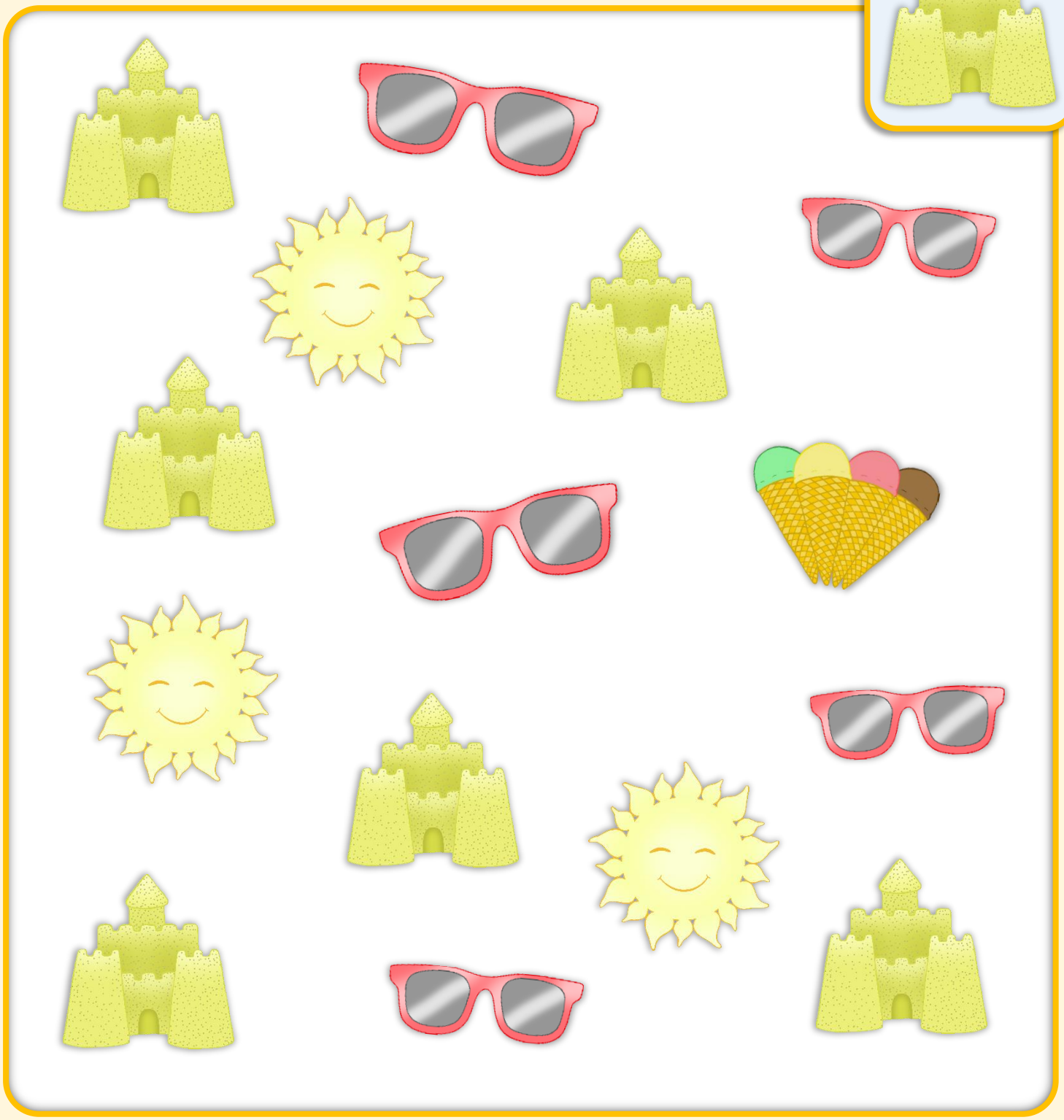

7	2	6

© 2022 Little Owls Resources

How many watermelons are there?

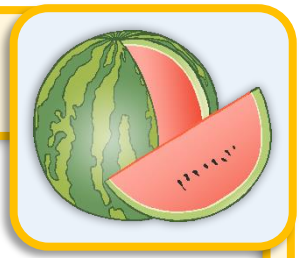

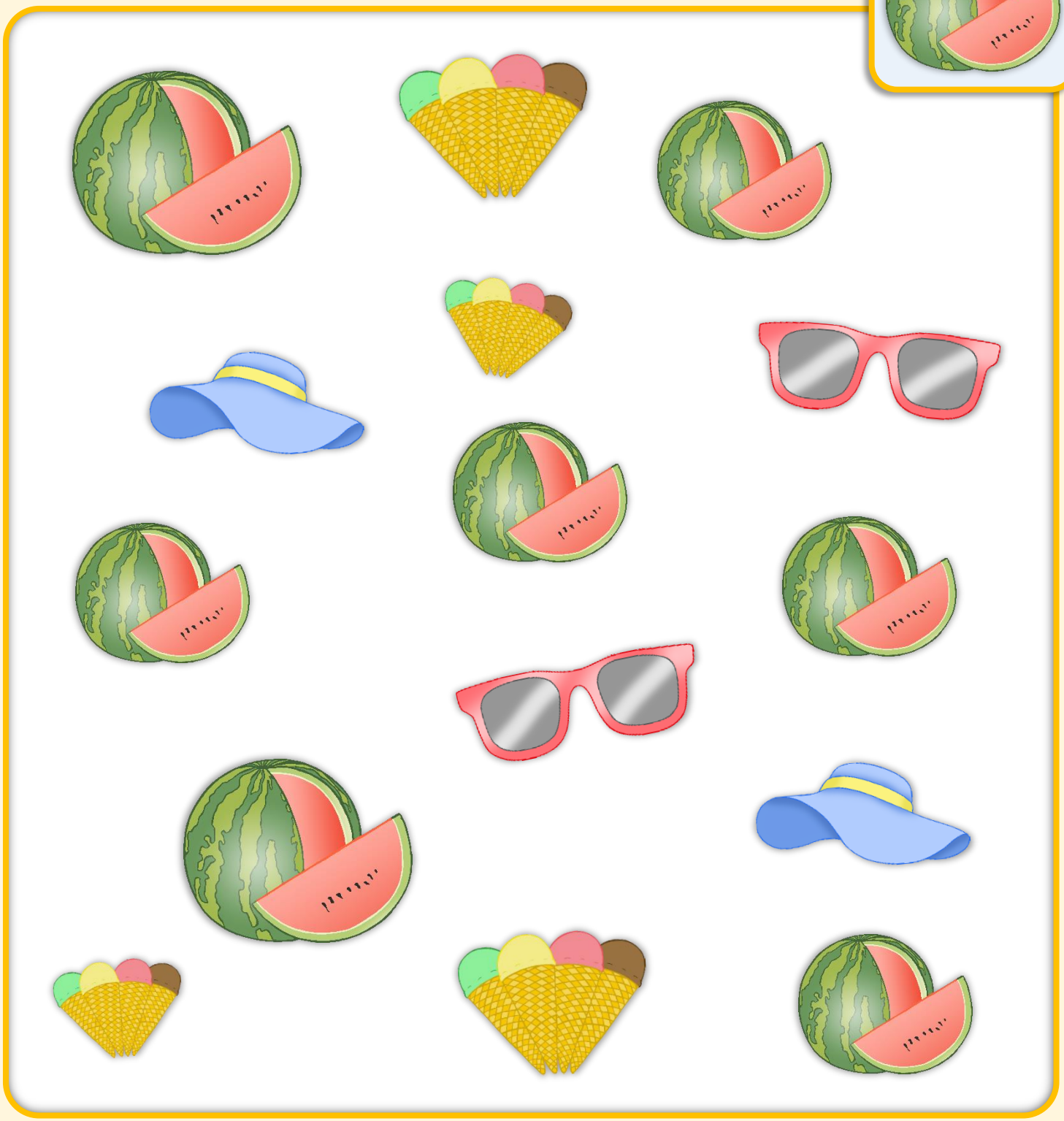

8	4	7

© 2022 Little Owls Resources